Name_____

Reflections

E 6-11
VISUAL THINKING

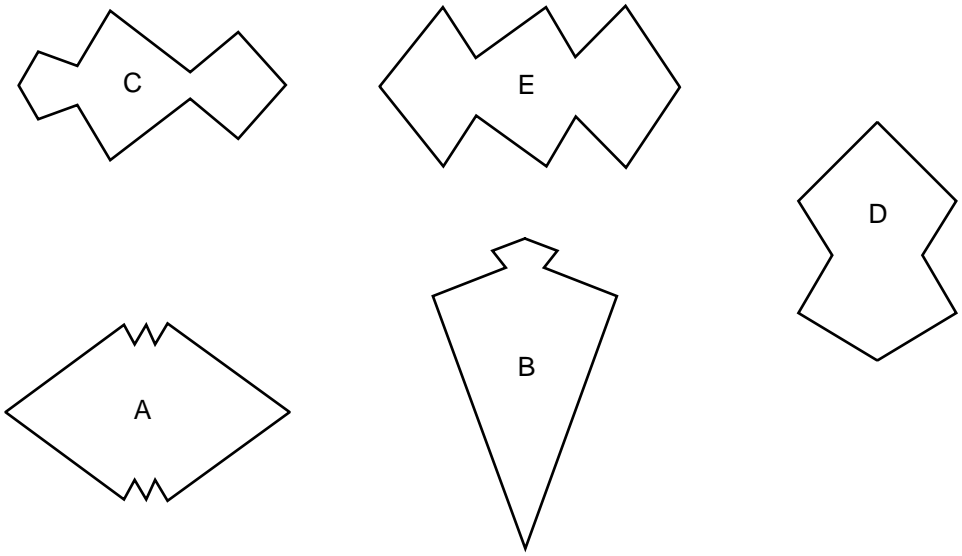

Write the letter of the figure that would be created by reflecting each shape over the dashed line of symmetry.

1.

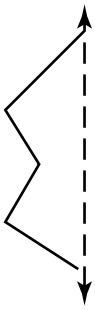

_____

2.

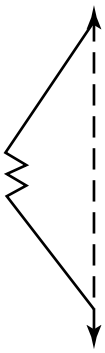

_____

3.

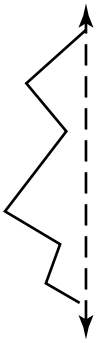

_____

4.

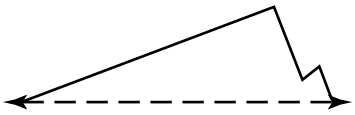

_____

5.

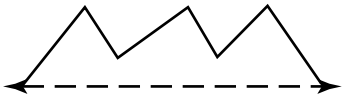

_____

© Pearson Education, Inc. 5