Name_____

Can You Match This?

E 6-4
PATTERNS

Study the polygon on the left. Then circle the letter of the polygon on the right that has the same name.

1.

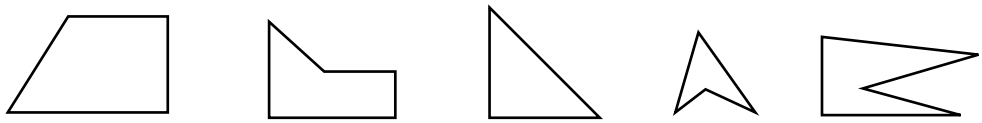

Quadrilateral **a.** **b.** **c.** **d.**

2.

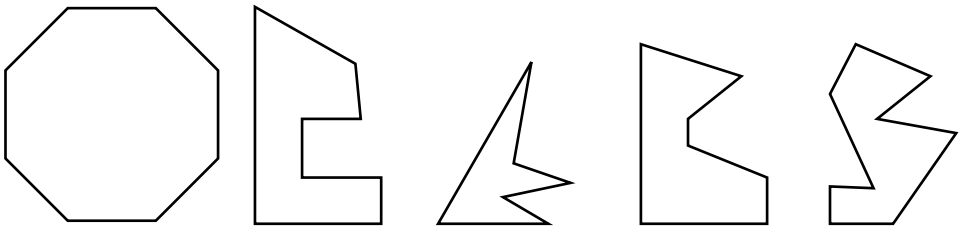

Octagon **a.** **b.** **c.** **d.**

3.

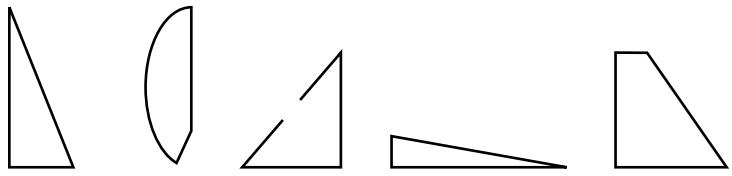

Triangle **a.** **b.** **c.** **d.**

4.

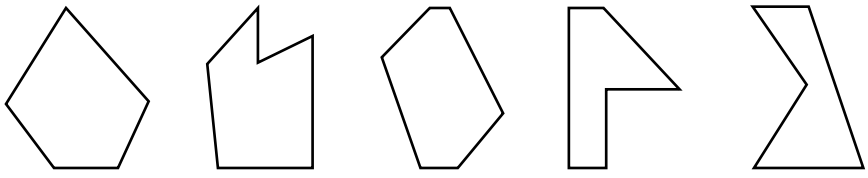

Pentagon **a.** **b.** **c.** **d.**

5.

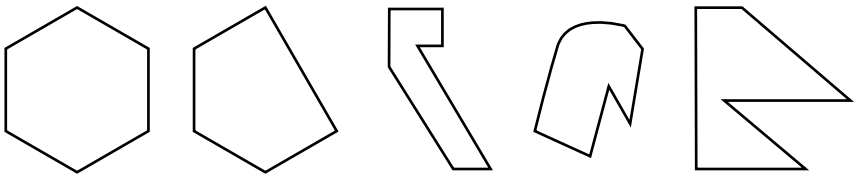

Hexagon **a.** **b.** **c.** **d.**

© Pearson Education, Inc. 5